NAME _____ DATE _____

SUBTRACTION WORD PROBLEMS

Read the story. Cross off the items that are leaving the story.
Then complete the number bond, number sentence and number statement.

1)

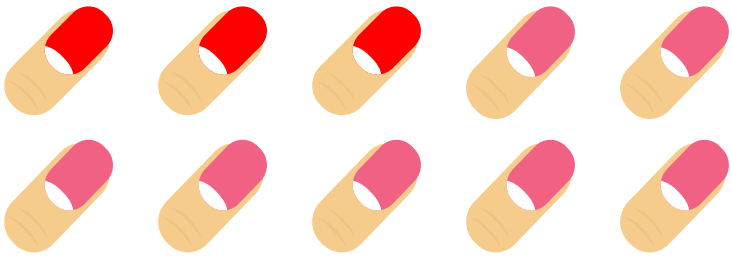

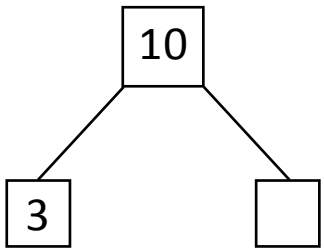

Julie paints her finger nails on both hands. First she paints 3 red. She paints the rest pink. How many fingernails are pink?

10 − 3 = ___.

Julie paints ___ fingernails pink.

2)

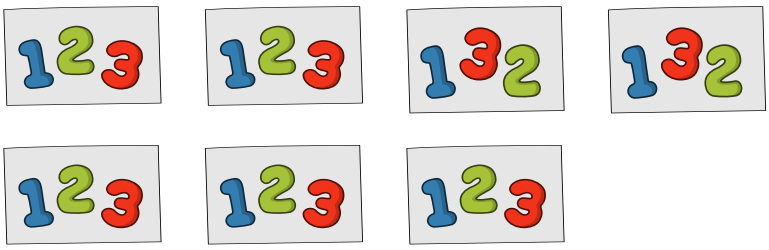

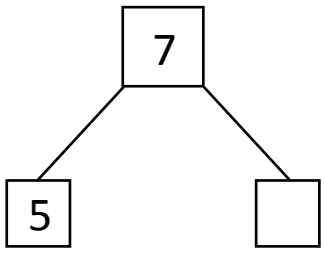

Toby solved 7 problems. 5 problems are got right answer. How many problems got wrong answer?

7 − 5 = ___.

___ problems got wrong answer.

3)

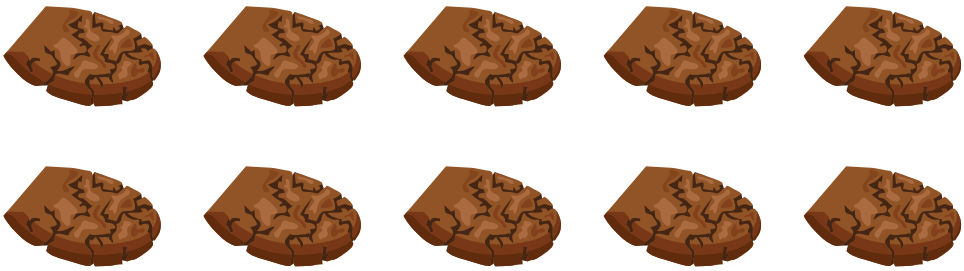

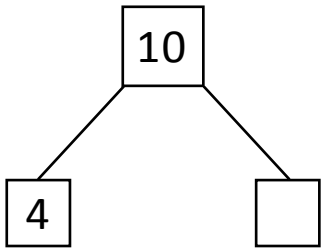

Mark prepared 10 cookies for his friends. 4 friends ate 4 cookies. How many cookies are left with Mark?

10 − 4 = ___.

Mark is left with ___ cookies.

edubuzzkids.com © 2013. All Rights Reserved.